Vegetable Maths Masters: Addition Handout

Lily and Krish are at the shop. Can you add up how many vegetables they have in their baskets?

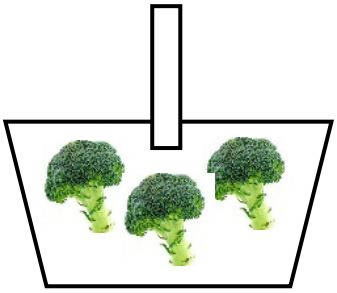

+

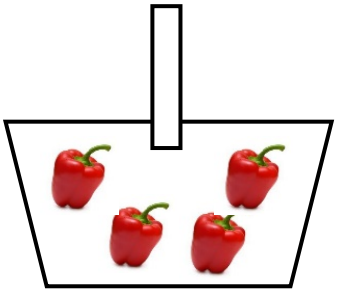

= 7

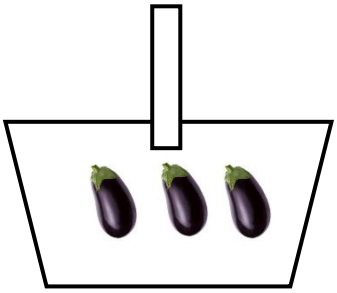

+

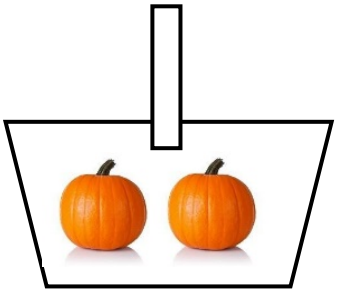

=

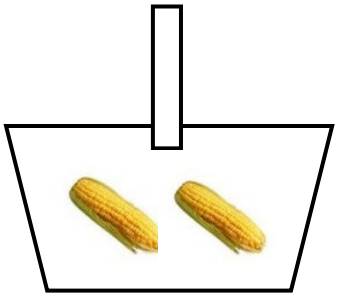

+

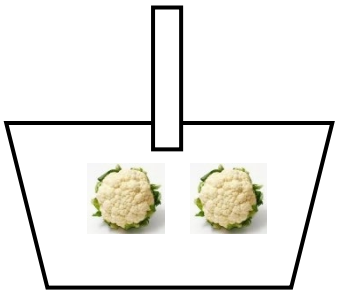

=

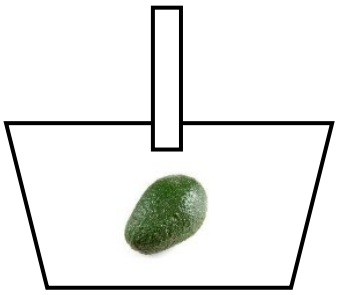

+

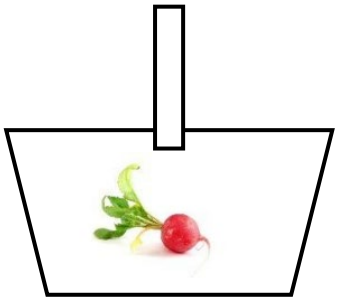

=

---

www.vegetablemathsmasters.co.uk

Handout created by Charlotte Webber & Claire Farrow

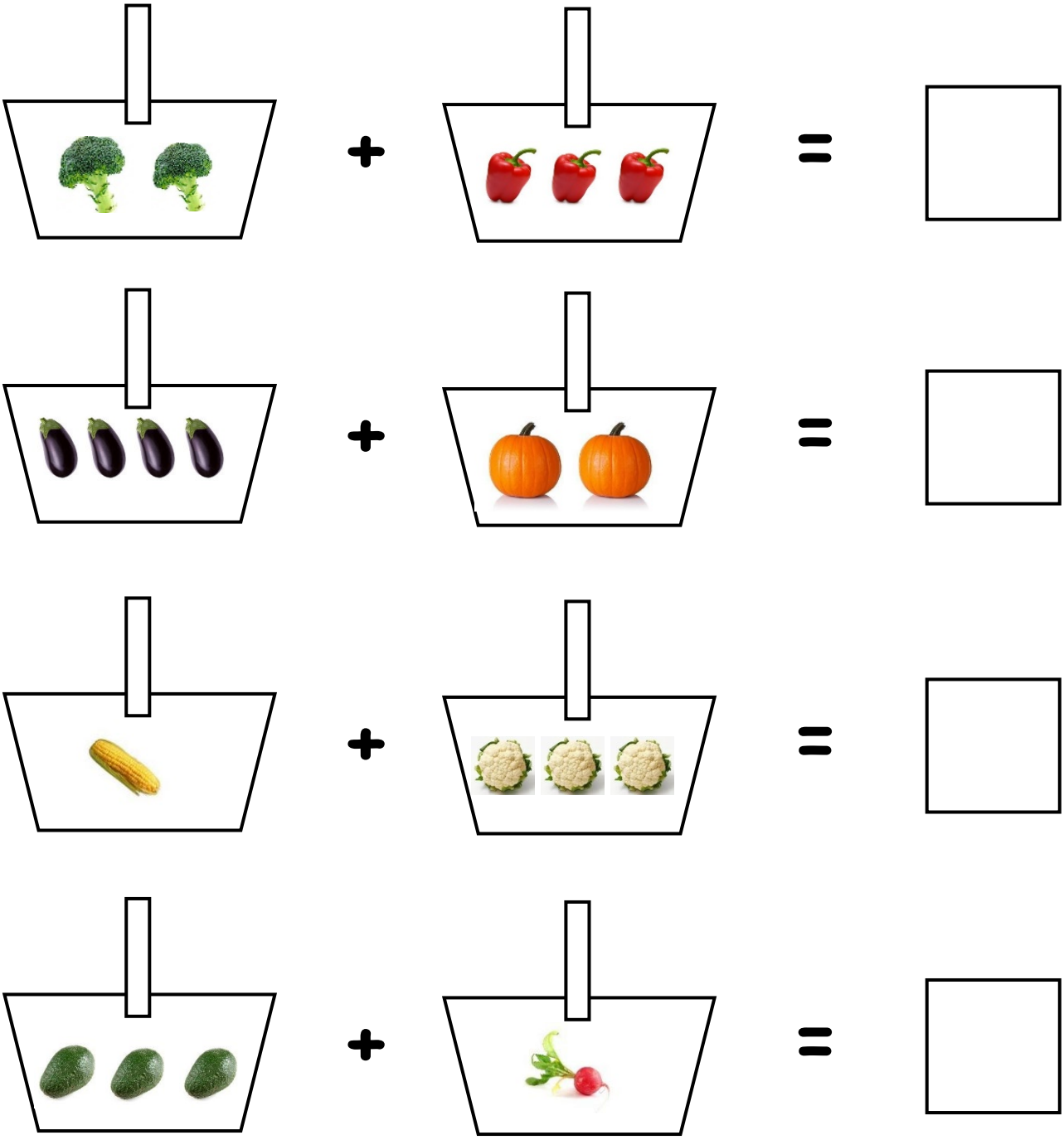

Lily and Krish are at the shop. Can you add up how many vegetables they have in their baskets?