Vegetable Maths Masters: Counting Handout

Can you count how many vegetables there are on each plate?

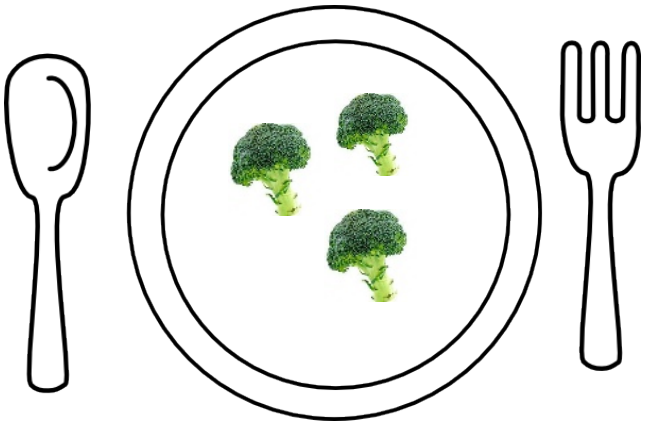

There are _3_____ broccoli florets on this plate.

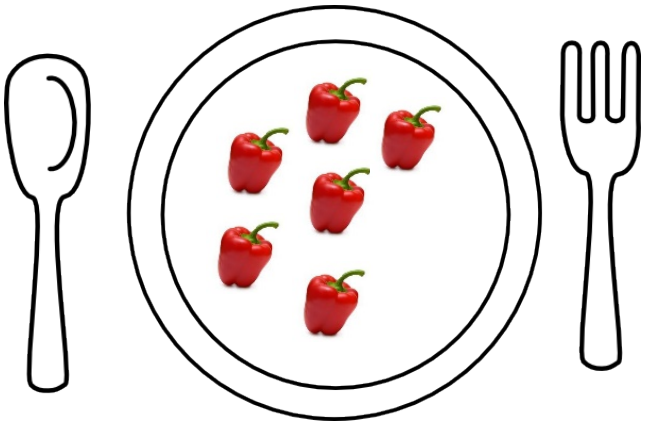

There are _____ red peppers on this plate.

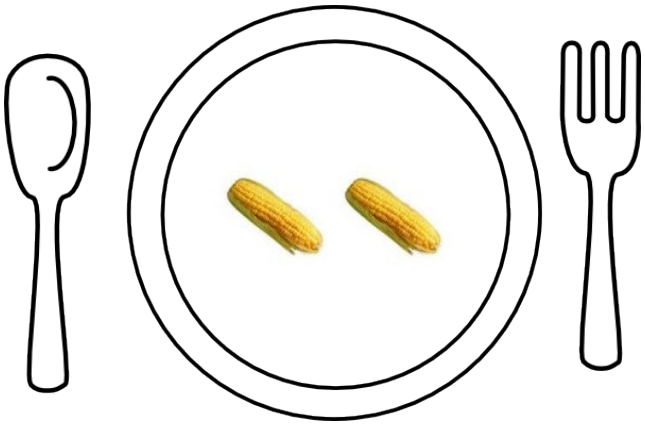

There are _____ corn on the cob on this plate.

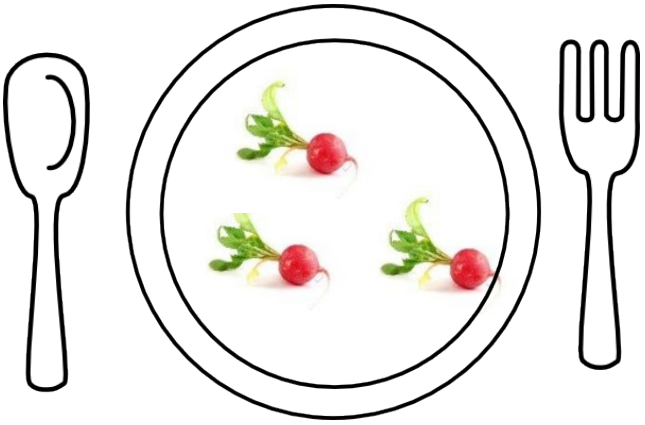

There are _____ radishes on this plate.

www.vegetablemathsmasters.co.uk
Handout created by Charlotte Webber & Claire Farrow

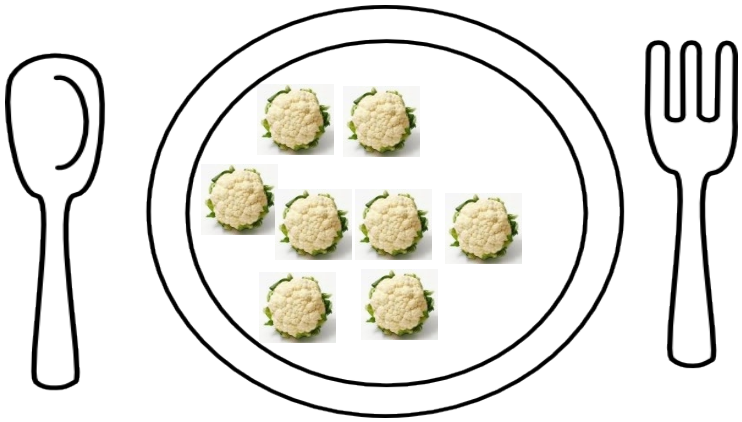

There are _____ cauliflowers on this plate.

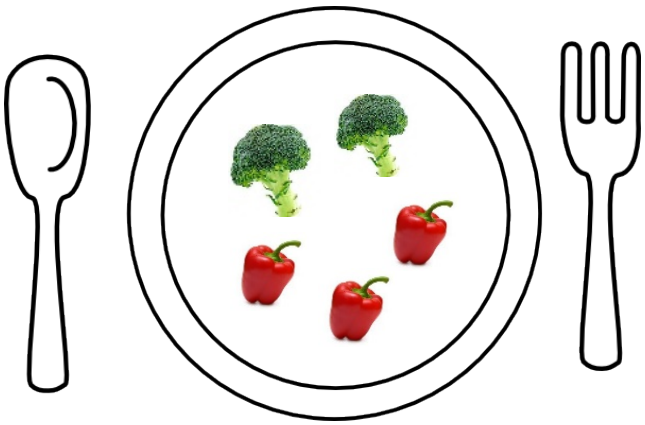

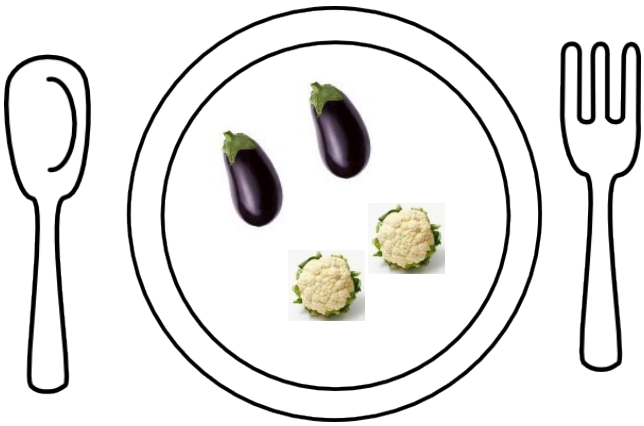

There are _____ broccoli florets and _____ red peppers on this plate. There are _____ vegetables altogether.

There are _____ aubergines and _____ cauliflowers on this plate. There are _____ vegetables altogether.